Les constructions avec des cubes

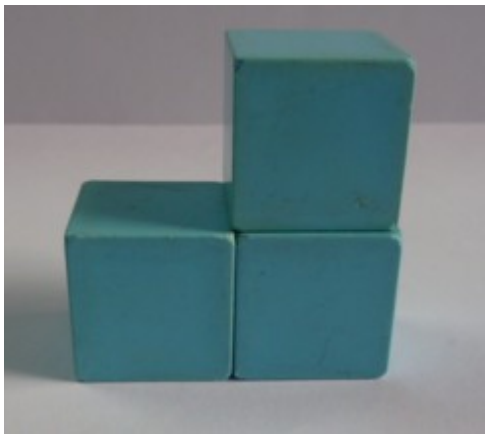

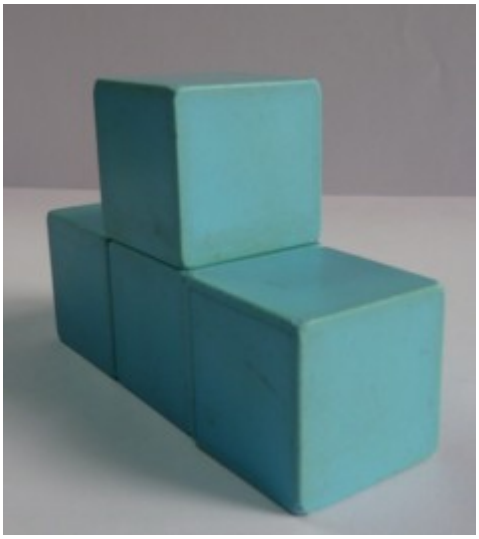

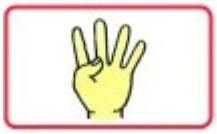

Quelle construction utilise 4 cubes?

4

Les constructions avec des cubes

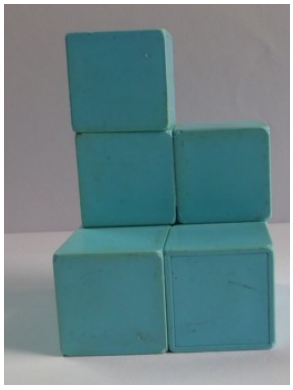

A

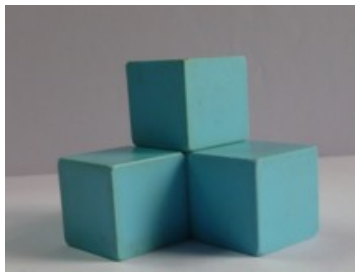

B

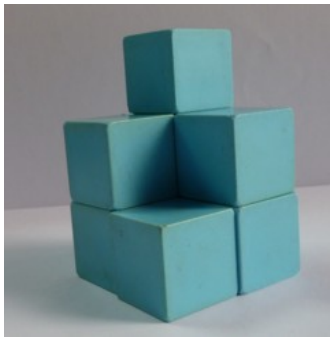

C

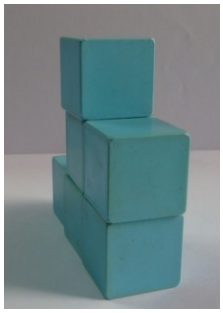

D

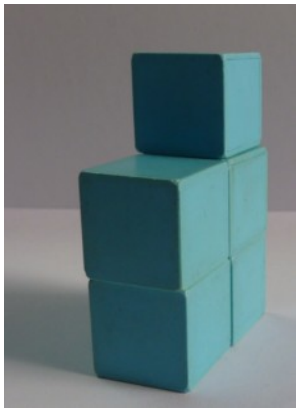

E

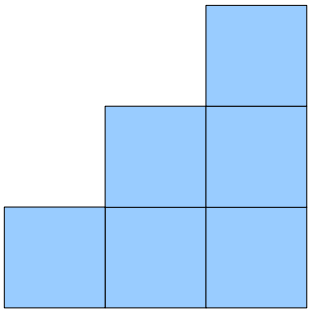

La maîtresse a représenté la construction de Lola. Retrouve-la.

Les constructions avec des cubes

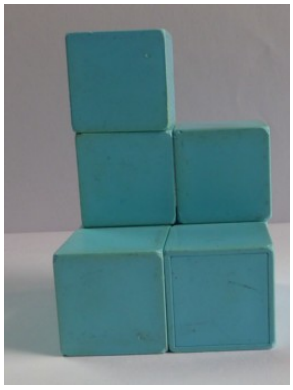

A

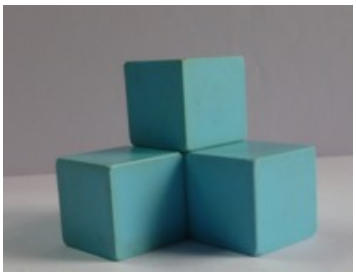

B

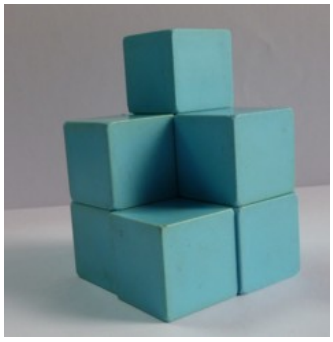

C

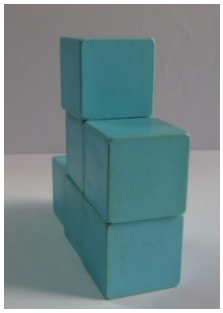

D

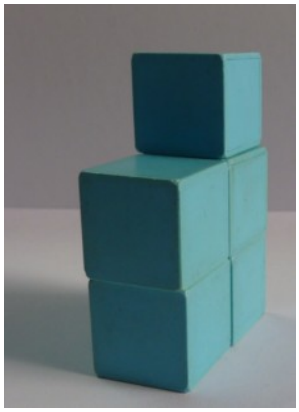

E

Quelle construction utilise 7 cubes?

Cycle 2 Les constructions avec des cubes

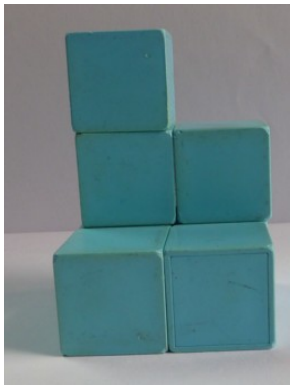

A

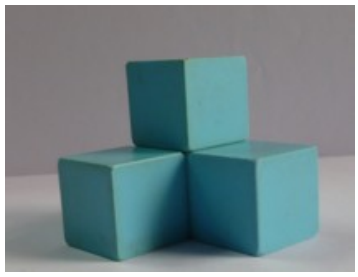

B

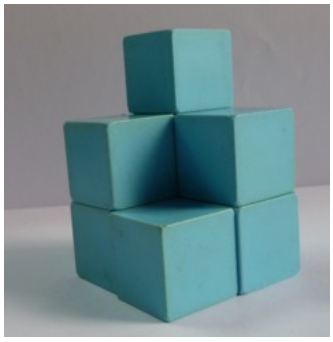

C

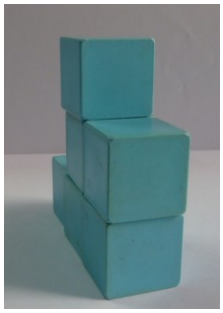

D

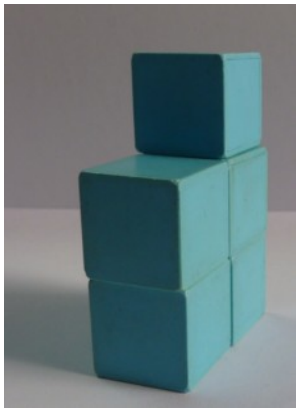

E

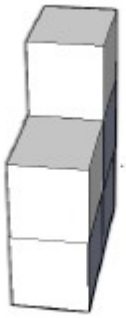

1

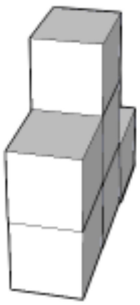

2

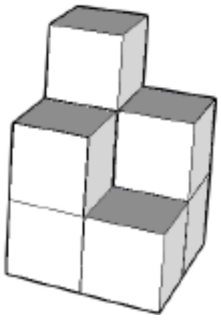

3

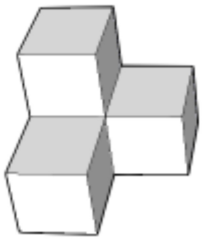

4

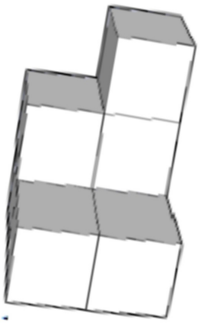

5

Associe le dessin et la photo de chaque construction.